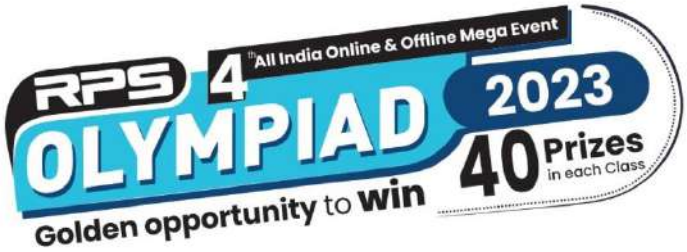

Phase – II **Question Paper** **Class - I**

M.M:40 **Time:60 Minutes**

OFFLINE EXAMINATION (PHASE–II)

Name:_____Reg. No._____Mobile No._____

General Instructions:

1. Duration of the examination is 60 Minutes. Question Paper contains 40 questions with maximum 40 marks.
2. There will be negative marking in Phase – II, i.e.¼ mark will be deducted for each incorrect answer.
3. Use of gadgets is not allowed.
4. Students must abide by the instructions issued during the examination by the invigilator or the centre incharge.
5. Before attempting the question paper ensure that it contains all pages & no question is missing.
6. Immediately fill the particulars on this page of the test booklet and **OMR** with **BLACK** ballpoint pen only. Use of pencil is strictly prohibited.
7. Write the correct response **(A, B, C or D)** in the box against the question number in the answer sheet.
8. Use CAPITAL LETTERS **(A, B, C or D)** only .

Correct Method **Wrong Method**

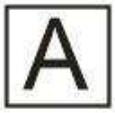

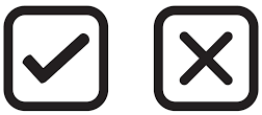

Student's Signature Invigilator's Signature

English (10 Marks)

Q1. **Choose the Proper and Common Noun in the given sentence:**

Aradhya looks beautiful in her new dress.

A) Aradhya, dress

B) Aradhya, looks

C) Aradhya, new

D) dress, looks

Q2. **Choose the correct Pronoun for the underlined Nouns:**

Ali, Rahul and Geeta are going for a walk.

A) We

B) They

C) He

D) It

Q3. **Choose the correct action word from the given sentence:**

My mother cooks tasty food.

A) tasty

B) food

C) cooks

D) mother

Q4. **Choose the correct Adjective from the given sentence:**

There are five eggs in the nest.

A) eggs

B) are

C) nest

D) five

Q5. **Fill in the blank with the correct option:**

The children _____ playing in the park.

A) is

B) am

C) are

D) None of these

Q6. **Fill in the blank with the correct Preposition:**

The book is lying _____ the table.

A) between

B) in

C) under

D) on

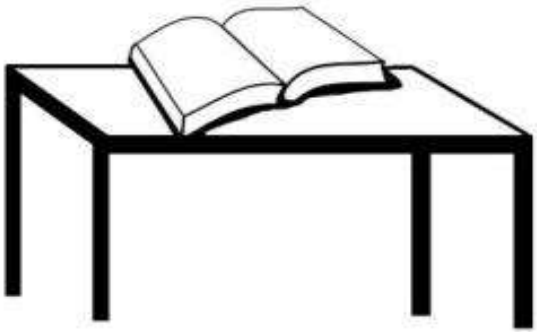

Q7. **Fill in the blank with the Plural form of the word given in the bracket:**

The _____ are eating cheese. (mouse)

A) mouse

B) mice

C) mices

D) mouses

Q8. **Fill in the blank with the opposite gender of the word given in the bracket:**

My _____ lives in Delhi. (nephew)

A) baby

B) nieces

C) nice

D) niece

Q9. **Rearrange the words to form a meaningful sentence:**

sleeping / the / girl / is

A) The sleeping is girl.

B) The girl is sleeping.

C) Girl is the sleeping.

D) None of these

Q10. **Read the paragraph and answer the question that follows it:**

This is my little kitty, Belle. Her fur is soft and white. She is very pretty. Belle is sitting on her bed. She is my favourite pet.

Belle has _____ and _____ fur.

A) soft and white

B) bed and white

C) soft and rough

D) white and red

Mathematics (10 Marks)

Q11. Which number will come in place of 'P'?

P – 4 = 9

Apple 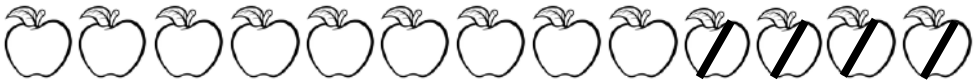

A) 11

B) 12

C) 13

D) 14

Q12. Kritika bought 79 oranges and Deepika bought 12 oranges. How many oranges did they buy in all?

A) 89

B) 91

C) 72

D) 67

Q13.

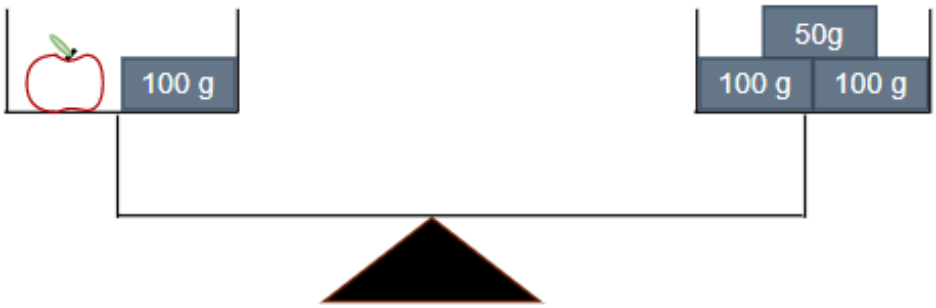

What is the weight of the apple?

A) 200 g

B) 150 g

C) 250 g

D) 300 g

Q14. If today is Friday, what will it be day after tomorrow?

A) Tuesday

B) Thursday

C) Saturday

D) Sunday

Q15.

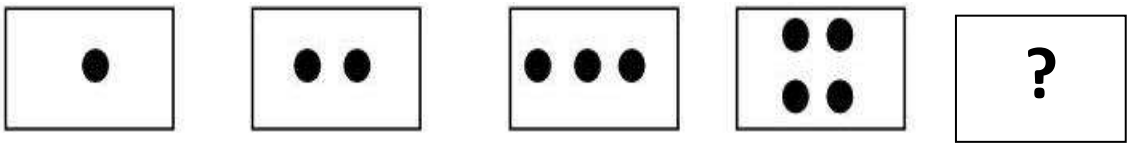

What comes next in the pattern?

A) 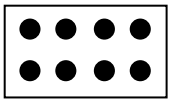

B) 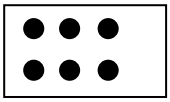

C) 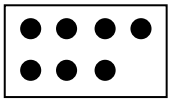

D) 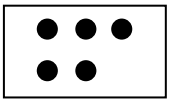

Q16.

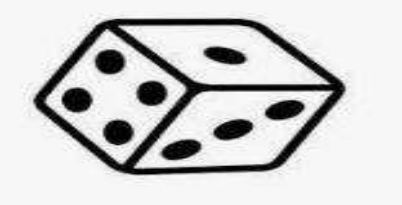

Number of faces in the given shape is:

A) 8

B) 6

C) 12

D) 4

Q17. Rohan has 3 coins of ₹2 each and Kriti has 2 coins of ₹5 each. Then, the total money with them is:

A) ₹7

B) ₹15

C) ₹16

D) ₹20

Q18.Which month comes just before February?

A) January

B) March

C) April

D) December

Q19.

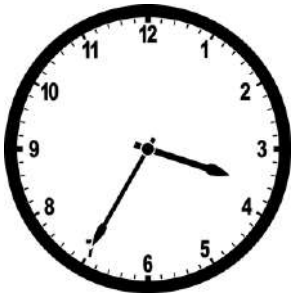

The time shown by the hands of a clock is_____.

A) 3:07

B) 3:45

C)3:25

D)3:35

Q20.

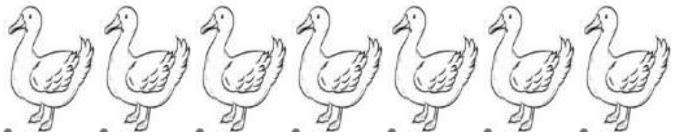

How many legs do 7 ducks have?

A) 12

B) 14

C) 16

D) 20

E.V.S (10 Marks)

Q21. Which one of the following guards our house?

A) Nurse

B) Watchman

C) Municipal Committee

D) Both b and c

Q22. Which of the following fruit contains only one seed?

A) Apple

B) Papaya

C) Brinjal

D) Mango

Q23. Covering your nose_____ while sneezing is a good habit.

A) always

B) never

C) sometimes

D) None of these

Q24. Which of the following is a man-made fibre?

A) Cotton

B) Silk

C) Nylon

D) Wool

Q25. **Match Column I with Column II and select the correct option:**

Column I	**Column II**
a) Zebra Crossing	1) To cross the road
b) Red Light	2) To walk
c) Footpath	3) Ready to move
d) Yellow Light	4) Stop

A) a)-1 b)-4 c)- 2 d)- 3

B) a)-2 b)-4 c)- 1 d)- 3

C) a)-4 b)-3 c)- 2 d)- 1

D) a)- 2 b)-4 c)- 3 d)- 1

Q26. I have two horns and my body is covered with a thick coat. My hair is used for making wool. Who am I?

A) Cat

B) Deer

C) Sheep

D) Lion

Q27. _____ is used to carry sick and injured people.

A) Aeroplane

B) Boat

C) Car

D) Ambulance

Q28. Which planet has the highest number of moons?

A) Jupiter

B) Saturn

C) Uranus

D) Neptune

Q29. What is weather? Select the best answer.

A) Weather is the wind.

B) Weather is a cloud.

C) Weather is the condition of the atmosphere at a given place and time.

D) None of these

Q30. Which one of the following is the characteristic of a living thing?

A) Living things do not need food.

B) Living things grow.

C) Living things cannot move.

D) Living things cannot breathe.

G.K. (10 Marks)

Q31.

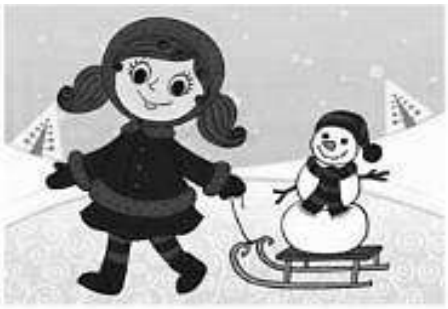

Which type of weather is shown in this picture?

A) Cloudy

B) Snowy

C) Sunny

D) Rainy

Q32. Which is the National River of India?

A) Brahmaputra

B) Chenab

C) Ganga

D) Narmada

Q33. What is the full name of Mahatma Gandhi?

A) Mohan Das Karam Chand Gandhi

B) Mohan Das Kabir Gandhi

C) Babu Rao Karam Chand Gandhi

D) Mohan Rao Karam Chand Gandhi

Q34. Which one of the following is incorrectly matched?

A) Festivals of lights - Diwali

B) Festivals of colors - Holi

C) Birth of Jesus Christ - Christmas

D) Birth of Lord Rama - Gurupurab

Q35. Our _____helps us to feel the things we touch.

A) eyes

B) skin

C) nose

D) hair

Q36. Which one of the following is not a good habit?

A) Covering the mouth while sneezing.

B) Keeping things in their proper place after using them.

C) Spitting on the road or on the walls of a house.

D) Throwing waste into the dustbin.

Q37. What is a Computer placed on a table known as?

A) Desktop

B) Laptop

C) Palm Top

D) Both b and c

Q38. What kind of clothes do you wear during winters?

A) Cotton

B) Silky

C) Woollen

D) Nylon

Q39.

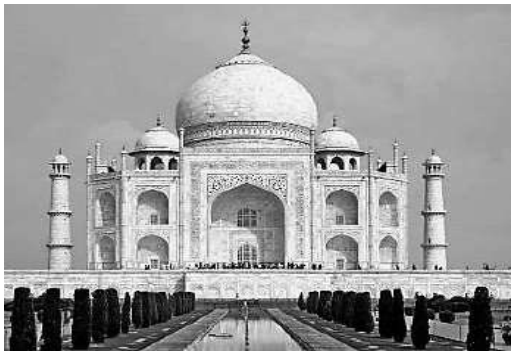

This Islamic architecture was built by Shah Jahan as a memorial to his wife. Name it.

A) Red Fort

B) Taj Mahal

C) Qutub Minar

D) Fatehpur Sikri

Q40. Which animal is used to pull a Bullock cart?

A) Camel

B) Bull

C) Dog

D) Elephant

SPACE FOR ROUGH WORK

BRITISH COUNCIL

RPS GROUP OF SCHOOLS

Under the aegis of RPS Education Society, M/Garh

Dreams Come True

FIT INDIA

Mahak
NEET TOPPER
Marks Obt. 695
AIR 8

Manayata Dass
1st POSITION
IN INTERNATIONAL CLASSICAL DANCE FESTIVAL AND COMPETITION

Robin & Team
PLAYED AT NATIONAL LEVEL IN CBSE FOOTBALL CLUSTER 2023

Vinayak
X CLASS TOPPER
99.2%

Ayush
JEE TOPPER
AIR 42

360° Approach
Towards Holistic Growth

MAHENDERGARH CAMPUS
3rd Mile Stone, Satnali Road, M/Garh, Hr.
Ph.: 01285-222645, 9416150201
E : rpskhatod@gmail.com
W : www.rpsmgarh.edu.in

REWARI CAMPUS
6th Mile Stone, Delhi Road, Rewari, Hr.
Ph.: 01274-240645, 9812452310
E : rpsrewari@gmail.com
W : www.rpsrewari.edu.in

DHARUHERA CAMPUS
Dharuhera-Bhiwadi Expressway, Dharuhera, Hr.
Ph.: 01274-297457, 9467064534
E : rpsdharuhera@gmail.com
W : www.rpsdharuhera.edu.in

NARNAUL CAMPUS
4th Mile Stone, Rewari Road, Narnaul, Hr.
Ph.: 01282-248014, 8198976666
E : rpsschoolnarnaul@gmail.com
W : www.rpsnarnaul.edu.in

HANSI CAMPUS
8th Mile Stone, Delhi Road, Hansi (Hisar)
Ph.: 9813196969, 9896100407
E : rpshansi@gmail.com
W : www.rpshansi.edu.in

KOSLI CAMPUS
Malesiyawas Road, Kosli (Rewari), Hr.
Ph.: 9255148141
E : rpskosli@gmail.com
W : www.rpskosli.edu.in

GURUGRAM SEC. 50
Opp. Arcadia Market
Ph.: 8409 98 98 98
E : info@rpsgurugram50.edu.in
W : www.rpsgurugram50.edu.in

GURUGRAM SEC. 89
Central Periphery Road
Ph.: 8222999182
E : info@rpsgurugram89.edu.in
W : www.rpsgurugram89.edu.in

REWARI (II) CAMPUS
BMG ELEGANT CITY, Garhi Bolni Road, Sec. 26, Rewari Ph.: 9053555526
E : rpsrewari2@gmail.com
W : www.rpsrewari2.edu.in

BEHROR CAMPUS (RAJ.)
Sotanal, Behror (Rajasthan)
Ph.: 9416150201
E : rpsschoolbehror@gmail.com
W : www.rpsbehror.edu.in

KARNAL CAMPUS
Sec. 29, Alpha Int. City
Ph.: 8398000304 / 06
E : rpsschoolkarnal@gmail.com
W : www.rpskarnal.edu.in

HISAR CAMPUS
HUDA SEC. 16-17, HISAR
Ph.: 01662-356673, 8307760465
E : ipshisar2015@gmail.com
W: www.ipshisar.edu.in

KANINA CAMPUS
Rewari Road, Kanina, Distt. M/Garh
Ph.: 7086743636
E : rpsschoolkanina@gmail.com
W: www.rpskanina.com

GURUGRAM - SEC. 50
Main Sector Road, Rosewood City, Opp. McDonald's, Ph.: 8409 98 98 98
E : rpsgurugram50@gmail.com
W : www.rpsrosewoodcityggn50.com

ROHTAK CAMPUS
7th Milestone, Sonipat Road, Rohtak, Hr.
Ph.: 7419998800
E : www.rpsrohtak.edu.in

DHARUHERA-II CAMPUS
Main City, Sec. 5, Dharuhera, Hr.
Ph.: 9466741234
E : www.rpsdharuhera2.edu.in

DADRI CAMPUS
Dadri-Rohtak Road, Vill Misri, Charkhi Dadri, Hr.
Ph.: 8222048283 / 84
E : www.rpscharkhidadri.edu.in

RPS GROUP OF COLLEGES
8th Milestone, Delhi Bikaner State Highway No. 22, Balana, Satnali Road, Mahendergarh, Hr.

- RPS College of Engg. & Tech.
- RPS College of Management
- RPS (P.G.) Degree College
- RPS COLLEGE OF VETERINARY SCIENCES
- RPS Polytechnic College
- RPS College of Education

T : 01285-241431/2, 08222888337 / 8, 08222999153
W : www.rpsinstitutions.org
E : rpsbalanal@gmail.com