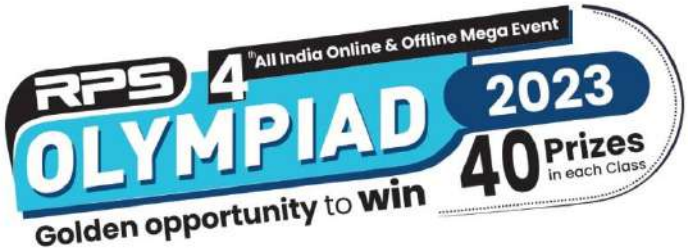

Phase – II **Question Paper** **Class - III**

M.M:60 **Time:60 Minutes**

OFFLINE EXAMINATION (PHASE–II)

Name:_____Reg. No._____Mobile No._____

General Instructions:

1. Duration of the examination is 60 Minutes. Question Paper contains 60 questions with maximum 60 marks.
2. There will be negative marking in Phase – II, i.e. ¼ mark will be deducted for each incorrect answer.
3. Use of gadgets is not allowed.
4. Students must abide by the instructions issued during the examination by the invigilator or the centre incharge.
5. Before attempting the question paper ensure that it contains all pages & no question is missing.
6. Immediately fill the particulars on this page of the test booklet and **OMR** with **BLACK** ballpoint pen only. Use of pencil is strictly prohibited.
7. Darken the bubbles completely. Do not put a tick☑ or across ☒. Fill the bubbles completely.
8. Half –filled or over-filled bubbles will not be read by the software & liable to be rejected.

Correct Method

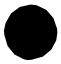

Wrong Method

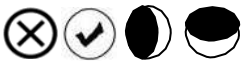

Student's Signature

Invigilator's Signature

English (15 Marks)

Q1. **Fill in the blank with the Collective Noun:**

He gave me a _____ of flowers on his birthday.

A) group

B) colony

C) bouquet

D) breed

Q2. **Fill in the blank with the synonym of the word 'costly':**

Ranjana brought a / an _____ watch from the market.

A) big

B) expensive

C) soft

D) far

Q3. **Identify the type of Adverb used in the sentence:**

Radha speaks softly.

A) Adverb of Time

B) Adverb of Place

C) Adverb of Quantity

D) Adverb of Manner

Q4. **Fill in the blank with the Adjective of Quantity in the sentence:**

There is _____ juice in the jug.

A) some

B) few

C) a few

D) a

Q5. **Identify the gender of the underlined Noun from the given options:**

The <u>doctor</u> called for an ambulance.

A) Masculine Gender

B) Neuter Gender

C) Common Gender

D) Feminine Gender

Q6. **Fill in the blank with a suitable Preposition:**

Soham is leaning _____ the wall.

A) over

B) above

C) between

D) against

Q7. **Which one of the following Conjunctions joins the given sentences correctly?**

Mona likes to eat bread. Mona likes to eat jam.

A) Mona likes to eat bread or jam.

B) Mona likes to eat bread and jam.

C) Mona likes to eat bread but jam.

D) Mona likes to eat bread so jam.

Q8. **Fill in the blanks with the suitable Articles:**

We wish to go to _____ beach on _____ sunny morning.

A) a, the

B) the, the

C) an, a

D) the, a

Q9. **Fill in the blank with a suitable word:**

Burning of plastic is not good for our _____.

A) envirnment

B) environmment

C) environment

D) envionment

Q10. **Fill in the blank with a suitable Pronoun:**

Sofia and I are good friends.

_____ like to play together.

A) They

B) We

C) Them

D) None of these

Q11. **Fill in the blank with the correct Homophone:**

Many _____ are found under the skin.

A) vanes

B) veins

C) vains

D) vaens

Q12. **Find out the antonym of the underlined word:**

He is running very fast.

A) slow

B) quick

C) easy

D) hard

Q13. **Identify the Adverb in the sentence:**

The boy asked repeatedly about his doubt.

A) asked

B) doubt

C) repeatedly

D) boy

Q14. **Choose the correct form of the Adjective given in the bracket and complete the blank:**

She is a _____ swimmer than him. (good)

A) good

B) better

C) best

D) very good

Q15. **Choose the correct Verb:**

He _____ to the bakery yesterday.

A) goes

B) gone

C) went

D) going

Mathematics (15 Marks)

Q16. By how much value will the numeral decrease, if we interchange the place of the symbols in the Roman Numeral VI?

A) 0

B) 1

C) 2

D) 3

Q17. The sum of two numbers is 1000. If one of them is 123, then the difference between two numbers is:

A) 752

B) 754

C) 877

D) 658

Q18. What comes next in the sequence?

ADG, HKN, ORU.....

A) VYB

B) VWY

C) WYZ

D) WZB

Q19. When 504 is divided by 6, the quotient so obtained is equal to the result of:

A) 50 + 44

B) 100 - 24

C) 50 + 24

D) 100 – 16

Q20.

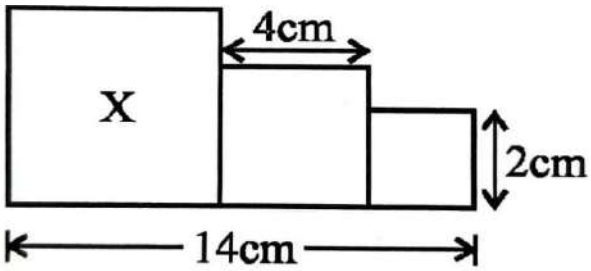

Following figure is made up of 3 squares. Find the length of each side of square X.

A) 6 cm

B) 9 cm

C) 8 cm

D) 7 cm

Q21. How many hours make one and a half day?

A) 24 hours
B) 48 hours
C) 12 hours
D) 36 hours

Q22. A shopkeeper brought 8 bags of sugar. The weight of each bag is 120 kg. What is the total weight of sugar bags?

A) 128 kg
B) 900 kg
C) 960 kg
D) 15 kg

Q23. Which of the following solids has one circular face and one vertex?

A) 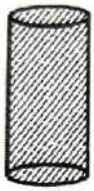

B) 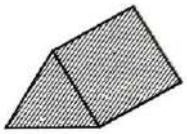

C) 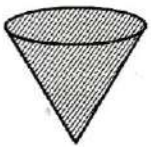

D) 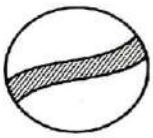

Q24. A school function started at quarter to eight in the evening and ended at quarter past ten. Aman left the function 45 minutes before it ended. At what time did Aman leave the school function?

A) 9:20 p.m.
B) 9:30 p.m.
C) 10:00 p.m.
D) 10:30 p.m.

Q25. Peter has ₹19 more than what Tom has. If Peter has ₹ 74, then find the amount which Tom has?

A) ₹ 65
B) ₹ 55
C) ₹ 93
D) ₹ 98

Q26. Which of these has the largest value?

A) 2 times of (2×2)
B) $\frac{1}{4}$ th of 8
C) 1×10
D) half of 22

Q27.

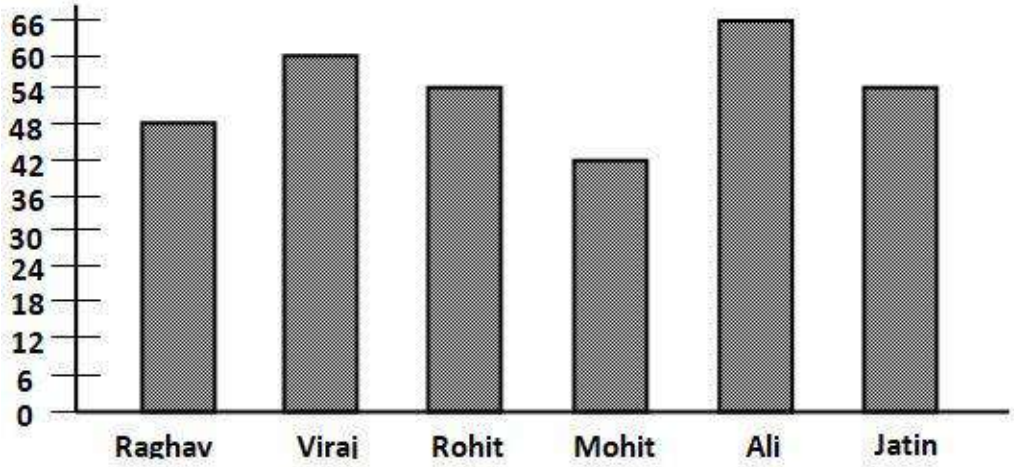

The given bar graph shows the time taken by competitors to run a 200 m race. Study the given graph and answer the following question:

Who took time more than 42 seconds but less than 50 seconds?

A) Raghav B) Ali C) Jatin D) Mohit

Q28.

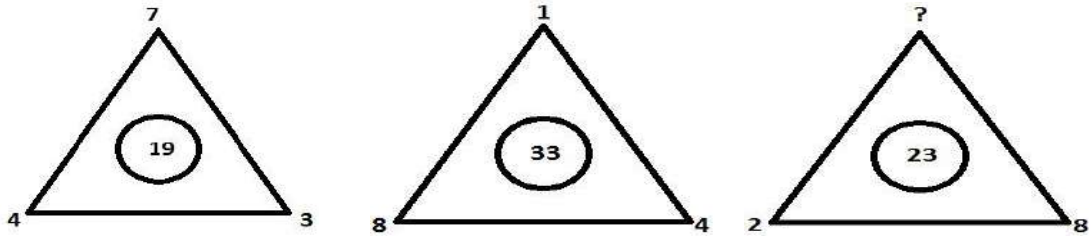

Which number should replace the question mark?

A) 7 B) 9 C) 5 D) 6

Q29.

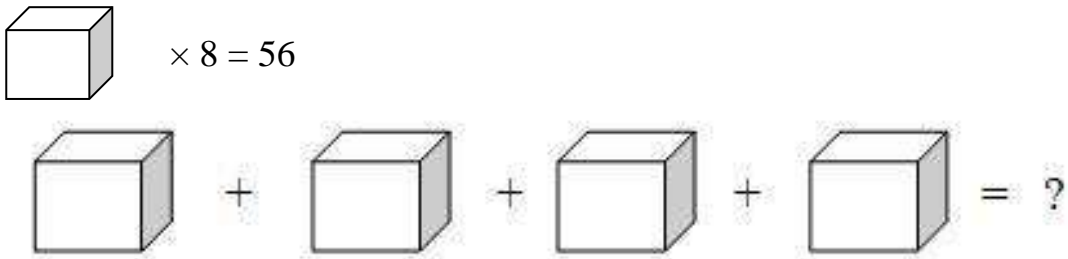

Find out the missing number?

A) 21 B) 28 C) 35 D) 42

Q30. Which of the following figure shows $\frac{1}{3}$ shaded part?

A) 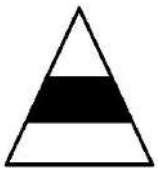

B) 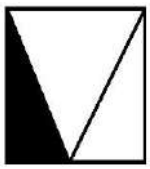

C) 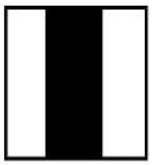

D) 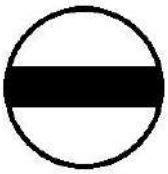

E.V.S (15 Marks)

Q31. A bleached leaf turning into a blue-black colour indicates the presence of _____.

A) protein in the leaf

B) starch in the leaf

C) vitamin in the leaf

D) water in the leaf

Q32. Which of the following plant increases the level of oxygen in water?

A) Hornwort

B) Lotus

C) Pine

D) None of these

Q33. Pulses are a rich source of:

A) Fibre

B) Roughage

C) Protein

D) Minerals

Q34. In which month of the year is *'Van Mahotsav'* celebrated?

A) August

B) September

C) July

D) February

Q35. Exposure to loud noise over a long period of time can cause _____.

A) dumbness

B) deafness

C) humbleness

D) paleness

Q36. Harmful substances which pollute air, water and land are called_____.

A) pollution

B) impurity

C) pollutants

D) micro-organisms

Q37. _____ is the primary cause of the current rise in the sea level.

A) Global warming

B) Thunderstorm

C) Lightning

D) Acid rain

Q38. The most fertile layer of the soil is the _____.

A) Top soil

B) Bed rock

C) Sub-Soil

D) None of these

Q39. Arrange the following types of soil according to their colour from the darkest to the lightest.

A. Humus-rich Soil

B. Sandy Soil

C. Clayey Soil

A) A, B, C

B) A, C, B

C) C, B, A,

D) C, A, B

Q40. Camouflage is a kind of adaptation in which an organism deceives others by merging its colour with the surroundings. Which of the following colours will best suit a chameleon to hide from its enemies in a forest when it sits on the branch of a tree?

A) Green

B) Blue

C) Red

D) Brown

Q41. Which of the following helps a whale to protect itself in cold temperature?

A) Long tail

B) Thick fur

C) A thick layer of fat

D) A hump

Q42. There are many people working at a construction site. As a part of the school project, Amita was asked to visit the construction site and make a list of people doing different kinds of work. She made a list of her observations. From the options given below, choose the option that is not likely to be present at the site?

A) Welder

B) Mason

C) Engineer

D) Teacher

Q43. **Which of the following statements is correct?**

Statement A: Children should play with other children and also on their own.

Statement B: Schools only encourage studies and not many games.

Statement C: Extracurricular activities in school play an important role in development.

A) A and C only

B) A, B and C

C) A only

D) A and B only

Q44. To which game is 'Punch' related?

A) Baseball

B) Boxing

C) Badminton

D) Volleyball

Q45. **Which of the following situations would violate the rights of children?**

I. Ravi was forced to lift heavy loads and work for long periods.

II. Sheena did not get proper health care facilities.

III. Radha is taking sick leave from school.

A) I and III

B) I and II

C) Only III

D) I, II and III

G.K. (15 Marks)

Q46. What is the National currency of the United Kingdom?

A) Taka

B) Paise

C) Yen

D) Pound Sterling

Q47. What is the ratio of length and width of the Indian flag?

A) 3:2

B) 2:3

C) 4:6

D) 4:2

Q48. Which female Tennis player has won the highest number of Grand slams?

A) Serena Williams

B) Martina Navratilova

C) Chris Evert

D) Steffi Graff

Q49. Silvassa is the capital of which union territory?

A) Daman and Diu

B) Dadra and Nagar Haveli

C) Puducherry

D) Andaman and Nicobar

Q50. Who was the inventor of Video games?

A) Karl Benz

B) Henry Moseley

C) Ralph Baer

D) Eli Whitney

Q51. Which official language is spoken in Jammu and Kashmir?

A) Konkani

B) Khasi

C) Urdu

D) Oriya

Q 52. Who has been appointed as the new Chairman of the Indian Space Research Organisation (ISRO)?

A) S.Somnath

B) Bhupendra Yadav

C) Ritu Karhidal

D) P.Kunhikrishnan

Q53. Which of the following sports does not make use of a ball?

A) Tennis

B) Hockey

C) Polo

D) Badminton

Q54. Khantumm Bamboo Dance is the dance form of which state?

A) Manipur

B) Nagaland

C) Mizoram

D) Sikkim

Q55. Who was the President of the Constitution Committee and played an important role in drafting the Constitution?

A) Mahatma Gandhi

B) Dr. B.R. Ambedkar

C) Both a and b

D) Jawaharlal Nehru

Q56. Which state has the highest number of National Parks in India?

A) Maharashtra

B) Manipur

C) Meghalaya

D) Madhya Pradesh

Q57. Who wrote the lyrics of the National Anthem of India?

A) Bankim Chandra Chatterjee

B) Annie Besant

C) Rabindranath Tagore

D) Ram Prasad Bismil

Q58. What is the celestial body in space that orbits around a larger body called?

A) Asteroid

B) Constellation

C) Natural Satellite

D) Star

Q59. iNCOVACC, approved as an intra-nasal booster dose for COVID, was developed by which company?

A) Serum Institute of India

B) Biological E Ltd

C) Bharat Biotech

D) None of these

Q60. Who is known as the 'Little Master' in cricket?

A) Parthiv Patel

B) Sunil Gavaskar

C) Sourav Ganguly

D) Virat Kohli

SPACE FOR ROUGH WORK

SPACE FOR ROUGH WORK

SPACE FOR ROUGH WORK

BRITISH COUNCIL

RPS GROUP OF SCHOOLS

Under the aegis of RPS Education Society, M/Garh

Dreams Come True

FIT INDIA

Mahak
NEET TOPPER
Marks 695
AIR 8

Manayata Dass
1st POSITION
IN INTERNATIONAL CLASSICAL DANCE FESTIVAL AND COMPETITION

Robin & Team
PLAYED AT NATIONAL LEVEL IN CBSE FOOTBALL CLUSTER 2023

Vinayak
X CLASS TOPPER
99.2%

Ayush
JEE TOPPER
AIR 42

360° Approach
Towards Holistic Growth

MAHENDERGARH CAMPUS
3rd Mile Stone, Satnali Road, M/Garh, Hr.
Ph.: 01285-222645, 9416150201
E : rpskhatod@gmail.com
W : www.rpsmgarh.edu.in

REWARI CAMPUS
6th Mile Stone, Delhi Road, Rewari, Hr.
Ph.: 01274-240645, 9812452310
E : rpsrewari@gmail.com
W : www.rpsrewari.edu.in

DHARUHERA CAMPUS
Dharuhera-Bhiwadi Expressway, Dharuhera, Hr.
Ph.: 01274-297457, 9467064534
E : rpsdharuhera@gmail.com
W : www.rpsdharuhera.edu.in

NARNAUL CAMPUS
4th Mile Stone, Rewari Road, Narnaul, Hr.
Ph.: 01282-248014, 8198976666
E : rpsschoolnarnaul@gmail.com
W : www.rpsnarnaul.edu.in

HANSI CAMPUS
8th Mile Stone, Delhi Road, Hansi (Hisar)
Ph.: 9813196969, 9896100407
E : rpshansi@gmail.com
W : www.rpshansi.edu.in

KOSLI CAMPUS
Malesiyawas Road, Kosli (Rewari), Hr.
Ph.: 9255148141
E : rpskosli@gmail.com
W : www.rpskosli.edu.in

GURUGRAM SEC. 50
Opp. Arcadia Market
Ph.: 8409 98 98 98
E : info@rpsgurugram50.edu.in
W : www.rpsgurugram50.edu.in

GURUGRAM SEC. 89
Central Periphery Road
Ph.: 8222999182
E : info@rpsgurugram89.edu.in
W : www.rpsgurugram89.edu.in

REWARI (II) CAMPUS
BMG ELEGANT CITY, Garhi Bolni Road,
Sec. 26, Rewari Ph.: 9053555526
E : rpsrewari2@gmail.com
W : www.rpsrewari2.edu.in

BEHROR CAMPUS (RAJ.)
Sotanal, Behror (Rajasthan)
Ph.: 9416150201
E : rpsschoolbehror@gmail.com
W : www.rpsbehror.edu.in

KARNAL CAMPUS
Sec. 29, Alpha Int. City
Ph.: 8398000304 / 06
E : rpsschoolkarnal@gmail.com
W : www.rpskarnal.edu.in

HISAR CAMPUS
HUDA SEC. 16-17, HISAR
Ph.: 01662-356673, 8307760465
E : ipshisar2015@gmail.com
W: www.ipshisar.edu.in

KANINA CAMPUS
NEW CAMPUS
Rewari Road, Kanina, Distt. M/Garh
Ph.: 7086743636
E : rpsschoolkanina@gmail.com
W: www.rpskanina.com

GURUGRAM - SEC. 50
NEW CAMPUS
Main Sector Road, Rosewood City,
Opp. McDonald's, Ph.: 8409 98 98 98
E : rpsgurugram50@gmail.com
W : www.rpsrosewoodcityggn50.com

ROHTAK CAMPUS
NEW CAMPUS
7th Milestone, Sonipat Road,
Rohtak, Hr.
Ph.: 7419998800
E : www.rpsrohtak.edu.in

DHARUHERA-II CAMPUS
NEW CAMPUS
Main City, Sec. 5,
Dharuhera, Hr.
Ph.: 9466741234
E : www.rpsdharuhera2.edu.in

DADRI CAMPUS
NEW CAMPUS
Dadri-Rohtak Road,
Vill Misri, Charkhi Dadri, Hr.
Ph.: 8222048283 / 84
E : www.rpscharkhidadri.edu.in

RPS GROUP OF COLLEGES
8th Milestone, Delhi Bikaner State Highway No. 22, Balana, Satnali Road, Mahendergarh, Hr.

- RPS College of Engg. & Tech.
- RPS College of Management
- RPS (P.G.) Degree College
- RPS COLLEGE OF VETERINARY SCIENCES
- RPS Polytechnic College
- RPS College of Education

T : 01285-241431/2, 08222888337 / 8, 08222999153
W : www.rpsinstitutions.org
E : rpsbalana1@gmail.com